KNEUS

Scholastic Aptitude Test

(KSAT - II)

Syllabus

and

Sample Questions

With

a Model Question Paper

CLASS - U.K.G.

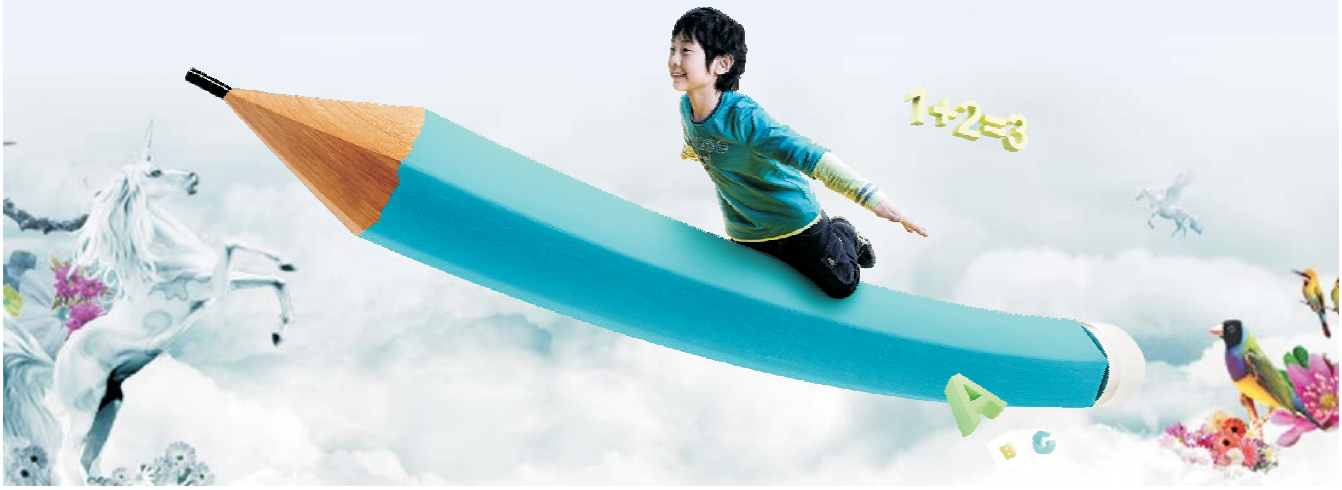

CLASS - U.K.G
ENGLISH

1. What is the capital letter of 'e' ?

   a) F ☐ b) E ☐

   c) L ☐ d) T ☐

2. What is the small letter of 'B'?

   a) b ☐ b) d ☐

   c) p ☐ d) q ☐

3. Which picture starts with letter 'U' ?

   a) 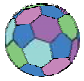 ☐ b) 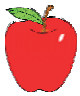 ☐ c) 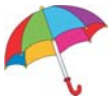 ☐ d) 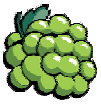 ☐

4. How many capital letters are there in the word 'UMBRELLA'?

   a) 3 ☐ b) 2 ☐

   c) 8 ☐ d) 4 ☐

5. How many small letters are there in the word 'mango'?

   a) 2 ☐ b) 5 ☐

   c) 3 ☐ d) 4 ☐

6. Which letter comes after 'G' ?

   a) H ☐ b) J ☐

   c) F ☐ d) E ☐

7. What comes after 'Qq' ?

   a) Oo ☐ b) Pp ☐

   c) Ss ☐ d) Rr ☐

8. Which letter comes between S and U?

   a) V ☐ b) T ☐

   c) W ☐ d) R ☐

9. Which of the following is a capital letter?

a) m ☐ b) w ☐

c) b ☐ d) K ☐

10.

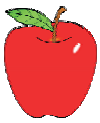

Which is the correct beginning letter of the picture?

a) K ☐ b) U ☐

c) A ☐ d) O ☐

11. Find the missing letter: P , Q , R , ___ , T

a) C ☐ b) U ☐

c) F ☐ d) S ☐

12. Which letter is odd?

a) L ☐ b) U ☐

c) m ☐ d) H ☐

13. Find the odd one:

a) Cc ☐ b) GG ☐

c) Ee ☐ d) Rr ☐

14. Find the missing letter: u , v , ___ , x , y , z

a) w ☐ b) n ☐

c) m ☐ d) u ☐

15. Which of the following is a vowel?

a) n ☐ b) c ☐

c) r ☐ d) i ☐

16. Which picture does not begin with letter 'C' ?

a) 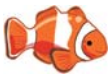 ☐ b) 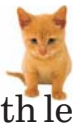 ☐ c) 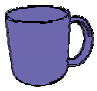 ☐ d) 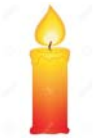 ☐

17. Which picture ends with letter 'N' ?

a) 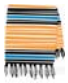 ☐ b) 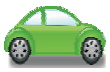 ☐ c) 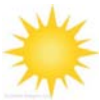 ☐ d) 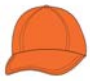 ☐

18. Which word starts with a vowel?

a) ant ☐ b) cup ☐

c) box ☐ d) bin ☐

19. Find the missing vowel C _ p :

a) o ☐ b) e ☐

c) i ☐ d) u ☐

20. How many vowels are there in the word 'around' ?

a) 4 ☐ b) 3 ☐

c) 2 ☐ d) 6 ☐

21. Which picture has 'a' sound in the middle?

a) 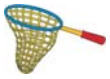 ☐ b) 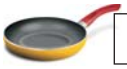 ☐ c) 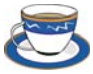 ☐ d) 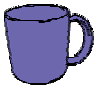 ☐

22. Which word ends with a vowel?

a) sea ☐ b) hen ☐

c) bus ☐ d) big ☐

23. Which word has vowel 'a' and 'e' both in it?

a) cap ☐ b) heat ☐

c) top ☐ d) jug ☐

24. Which word contains maximum number of vowels?

a) long ☐ b) small ☐

c) heavy ☐ d) please ☐

25. Find the correct vowel : m __ g

a) a ☐ b) i ☐

c) u ☐ d) e ☐

26. Which word is odd?

a) at ☐ b) am ☐

c) ban ☐ d) as ☐

27. Which is the rhyming word for 'CAP' ?

a) gap ☐ b) led ☐

c) hop ☐ d) bun ☐

28. Which set of words is rhyming?

a) ball-bus ☐ b) run-rat ☐

c) dip-dog ☐ d) pen-hen ☐

29. Which is the rhyming word for 'BALL'?

a) pill ☐ b) dull ☐

c) fall ☐ d) sell ☐

30. Which set of words is not rhyming?

a) cap-nap ☐ b) log-fit ☐

c) run-bun ☐ d) pet-net ☐

31. Which word is odd?

a) bat ☐ b) cat ☐

c) mat ☐ d) pig ☐

32. The correct spelling for 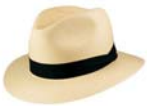 is :

a) hat ☐ b) hit ☐

c) hut ☐ d) none ☐

33. Which word goes with article 'an' ?

a) book ☐ b) apple ☐

b) bird ☐ d) none ☐

34. Which of the following is incorrect ?

a) an orange ☐ b) an ant ☐

c) an ball ☐ d) an egg ☐

35. What is the plural of 'PEN' ?

a) penss ☐ b) penns ☐

c) penes ☐ d) pens ☐

36. Which of the following is correct?

a) bat-bats ☐ b) cup-caps ☐

c) log-logss ☐ d) all are correct ☐

37. What is the opposite of 'cold' ?

a) hot ☐ b) hard ☐

c) small ☐ b) fat ☐

38. Which set of words is not rhyming?

a) old-gold ☐ b) ate-late ☐

c) eat-beat ☐ d) note-book ☐

39. Which sentence is incorrect?

a) This is a cap. 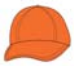 ☐ b) This is a flower. 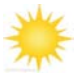 ☐

c) This is a Ball. 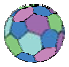 ☐ d) This is a bus. 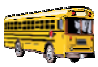 ☐

40. Find the correct word: A bird ___ a log. 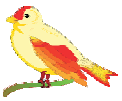

a) on ☐ b) under ☐

c) in ☐ d) none ☐

41. Which of the following is a colour?

a) rat ☐ b) red ☐

c) rib ☐ d) run ☐

42. Which word is odd?

a) ball ☐ b) cat ☐

c) doll ☐ d) hall ☐

43. What is the singular of 'CUPS' ?

a) cup ☐ b) cop ☐

c) cap ☐ d) none ☐

44. Complete the pair: bat and _____

a) book ☐ b) key ☐

c) pen ☐ d) ball ☐

45. Complete the sentence: 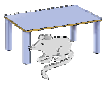 _____ under a table.

a) a dog ☐ b) a rat ☐

c) a cat ☐ d) a cow ☐

46. Which of the following is related with reading?

a) 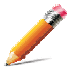 ☐ b) 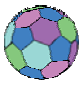 ☐ c) 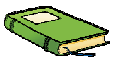 ☐ d) 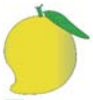 ☐

47. We have dinner in the _____.

a) morning ☐ b) night ☐

c) afternoon ☐ d) evening ☐

48. Find the correct action word: We _____ Football.

a) play ☐ b) talk ☐

c) eat ☐ d) walk ☐

49. Which of the following is correct?

a) an jug ☐ b) a ant ☐

c) a mug ☐ d) an log ☐

50. Complete it: Hi! I am giraffe. I am very _____ .

a) small ☐ b) tall ☐

c) heavy ☐ d) soft ☐

ANSWER - KEY

ENGLISH

1.	b	2.	a	3.	c	4.	c	5.	b	6.	a	7.	d
8.	b	9.	d	10.	c	11.	d	12.	c	13.	b	14.	a
15.	d	16.	a	17.	c	18.	a	19.	d	20.	b	21.	b
22.	a	23.	b	24.	d	25.	c	26.	c	27.	a	28.	d
29.	c	30.	b	31.	d	32.	a	33.	b	34.	c	35.	d
36.	a	37.	a	38.	d	39.	b	40.	a	41.	b	42.	b
43.	a	44.	d	45.	b	46.	c	47.	b	48.	a	49.	c
50.	b												

MATHEMATICS

SYLLABUS :

1. Counting 1 to 150
2. Backward counting 100 to 1
3. Number value 1 to 50
4. Number names 1 to 30
5. What comes before, after & in between
6. Shapes
7. Count and write
8. Missing numbers
9. Smaller/ Greater number
10. Smallest/Greatest number
11. Sequencing

1. Which number comes after 50?

   a) 51 ☐ b) 15 ☐

   c) 49 ☐ d) 05 ☐

2. Which number comes before 135?

   a) 136 ☐ b) 134 ☐

   c) 133 ☐ d) 137 ☐

3. Which number comes between 99 & 101?

a) 98 ☐ b) 102 ☐

c) 100 ☐ d) 90 ☐

4. Which is the greatest number?

a) 27 ☐ b) 79 ☐

c) 72 ☐ d) 97 ☐

5. Which is the smallest number?

a) 20 ☐ b) 51 ☐

c) 19 ☐ d) 31 ☐

6. Find the missing number: 87 , 88 , 89 , ____ , 91

a) 19 ☐ b) 90 ☐

c) 9 ☐ d) 99 ☐

7. Which number is greater than 80?

a) 89 ☐ b) 78 ☐

c) 29 ☐ d) 28 ☐

8. Which number is smaller than 100?

a) 109 ☐ b) 101 ☐

c) 103 ☐ d) 97 ☐

9. Find the missing number: 58 , 57 , ____ , 55 , 54

a) 56 ☐ b) 59 ☐

c) 65 ☐ d) 95 ☐

10. Find the odd one:

a) 19 ☐ b) 100 ☐

c) 17 ☐ d) 13 ☐

11. How do you write 20 in words?

a) TWELVE ☐ b) THIRTY ☐

c) TWENTY ☐ d) TWO ☐

12. Which of the following is a number name?

a) THREE ☐ b) TEA ☐

c) TREE ☐ d) NONE ☐

13. Write 'fifteen' in numeral.

a) 50 ☐ b) 51 ☐

c) 15 ☐ d) 5 ☐

14. Which number name is incorrect?

a) 11-ELEVEN ☐ b) 30-TWENTY ☐

c) 40-FORTY ☐ d) All are correct ☐

15. Which number name comes after 8 and rhyme with fine?

a) EIGHT ☐ b) TEN ☐

c) FOUR ☐ d) NINE ☐

16.

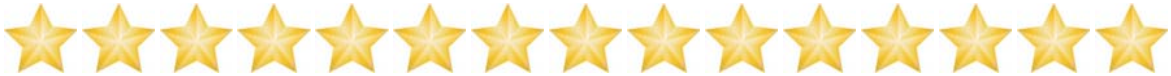

Count the stars and tell the correct number.

a) 10 ☐ b) 15 ☐

c) 12 ☐ d) 13 ☐

17. Which of the following is 5 in number?

a) 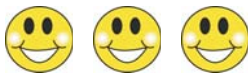 ☐ b) 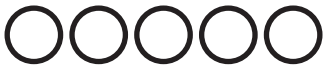 ☐

c) 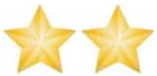 ☐ d) 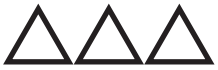 ☐

18. Find the maximum number of sweets:

a) 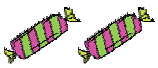 ☐ b) 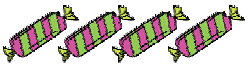 ☐

c) 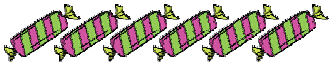 ☐ d) 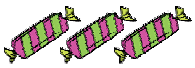 ☐

19. Find the minimum number of balls:

a) 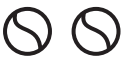 ☐ b) 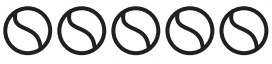 ☐

c) 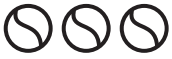 ☐ d) 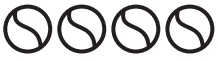 ☐

20. Which number is written in a square?

a) 2 ☐ b) 4 ☐

c) 3 ☐ d) 5 ☐

21. Which shape shows the face? 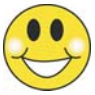

a) ☐ b) ☐ c) ☐ d) ☐

22.

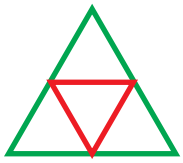

How many triangles are there in the given figure?

a) 6 ☐ b) 2 ☐

c) 4 ☐ d) 5 ☐

23. Find the biggest circle:

a) ☐ b) ☐ c) ☐ d) ☐

24. Which one is odd?

a) ☐ b) ☐ c) ☐ d) ☐

25. Which order is correct?

a) 5,3,4 ☐ b) 2,3,6 ☐

c) 8,7,1 ☐ d) 9,10,11 ☐

26. Which order is incorrect?

a) 10,11,12 ☐ b) 18,19,20 ☐

c) 15,20,12 ☐ d) All are correct ☐

27. Which of the following is odd?

a) 5-9 ☐ b) 7-8 ☐

c) 3-4 ☐ d) None ☐

28. Which of the following is odd?

a) 6-5 b) 4-3

c) 2-1 d) 8-9

29. Which pair is odd?

a) 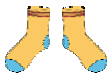 ☐ b) 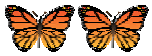 ☐ c) 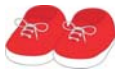 ☐ d) 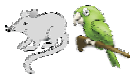 ☐

30. Which object is rectangle in shape?

a) 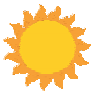 ☐ b) 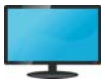 ☐ c) 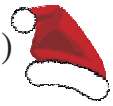 ☐ d) 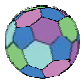 ☐

31. Complete the sequence: 2 , 4 , 6 , 8 , ____

a) 10 ☐ b) 18 ☐

c) 12 ☐ d) 16 ☐

32. Add : 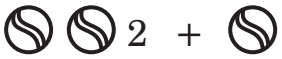 2 + 1 =

a) 2 ☐ b) 4 ☐

c) 3 ☐ d) 2 ☐

33. Subtract: 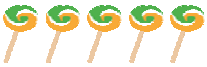 5 – 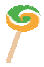 1 =

a) 3 ☐ b) 6 ☐

c) 2 ☐ d) 4 ☐

34. Complete the sequence: 10 , 20 , 30 , 40 , ____

a) 50 ☐ b) 70 ☐

c) 60 ☐ d) 80 ☐

35. Find the odd one:

a) 20 ☐ b) 88 ☐

c) 30 ☐ d) 50 ☐

36. Which tree is different ?

a) 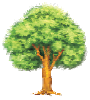 ☐ b) 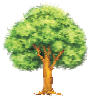 ☐ c) 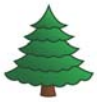 ☐ d) 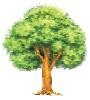 ☐

37.

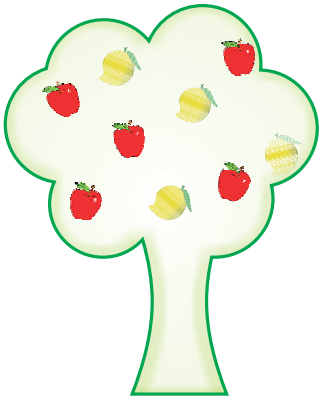

How many mangoes are there in the tree?

a) 3 ☐

b) 6 ☐

c) 2 ☐

d) 4 ☐

ANSWER - KEY

MATHS

1.	a	2.	b	3.	c	4.	d	5.	c	6.	b	7.	a
8.	d	9.	a	10.	b	11.	c	12.	a	13.	c	14.	d
15.	d	16.	b	17.	b	18.	c	19.	a	20.	b	21.	d
22.	d	23.	c	24.	b	25.	d	26.	c	27.	a	28.	d
29.	d	30.	b	31.	a	32.	c	33.	d	34.	a	35.	b
36.	c	37.	a										

G.K., SCIENCE AND SOCIAL STUDIES

SYLLABUS

1. Parts of the body
2. Fruits
3. Vegetables
4. Flowers
5. Domestic animals
6. Wild animals
7. Water animals
8. Birds
9. Insects
10. Helpers
11. Seasons
12. Festivals
13. My family
14. Transport
15. Colours
16. My country India
17. Earth and sky
18. Indoor and outdoor games
19. Name of the days
20. Name of the months
21. Daily activities
22. Living/non living things
23. Healthy and junk food
24. Places of worship
25. Clothes we wear
26. Things we see: in the classroom
    In the bedroom
    In the kitchen
    In the bathroom

G.K., SCIENCE AND SOCIAL STUDIES

1. Which fruit is red in colour?

a) 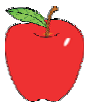 ☐ b) 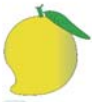 ☐ c) 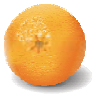 ☐ d) 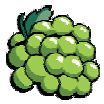 ☐

2. Which fruit grows in bunches?

a) 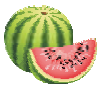 ☐ b) 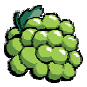 ☐ c) 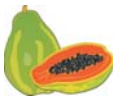 ☐ d) 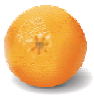 ☐

3. Which fruit is the king of all the fruits?

a) 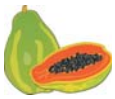 ☐ b) 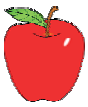 ☐ c) 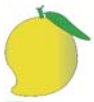 ☐ d) 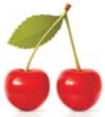 ☐

4. Which vegetable can be eaten raw?

a) 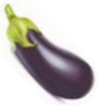 ☐ b) 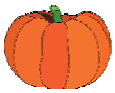 ☐ c) 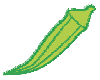 ☐ d) 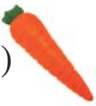 ☐

5. How many fingers do you have in one hand ?

a) 2 ☐ b) 10 ☐

c) 5 ☐ d) 1 ☐

6. Which body part helps us to see?

a) 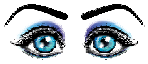 ☐ b) 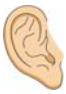 ☐ c) 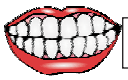 ☐ d) 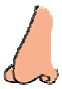 ☐

7. We can touch with the help of:

a) 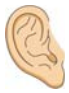 ☐ b 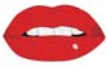 ☐ c) 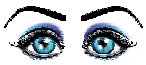 ☐ d) 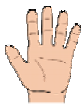 ☐

8. Which is our National flower?

a) 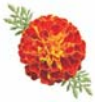 ☐ b) 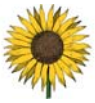 ☐ c) 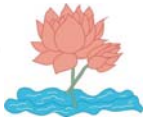 ☐ d) 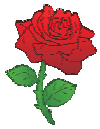 ☐

9. Which flower is yellow in colour?

a) 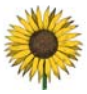 ☐ b) 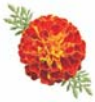 ☐ c) 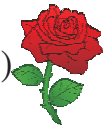 ☐ c 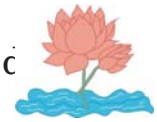 ☐

10. Which one is odd?

a) 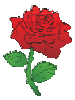 ☐ b) 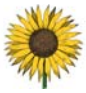 ☐ c) 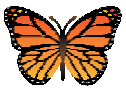 ☐ d) 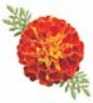 ☐

11. Which is a wild animal?

a) cat ☐ b) lion ☐

c) dog ☐ d) horse ☐

12. Which animal lives in water?

a) pig ☐ b) fox ☐

c) cow ☐ d) fish ☐

13. What do we get from cow?

a) 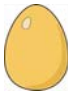 ☐ b) 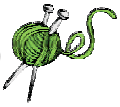 ☐ c) 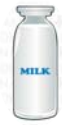

☐ d) 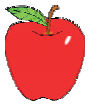 ☐

14. Which animal mews?

a) dog ☐ b) cat ☐

c) cow ☐ d) rat ☐

15. The young one of a dog is called:

a) pup ☐ b) pub ☐

c) cup ☐ d) cub ☐

16. Where do wild animals live?

a) hut ☐ b) tree ☐

c) sky ☐ d) forest ☐

17. Which bird can swim in water?

a) crow ☐ b) duck ☐

c) owl ☐ d) hen ☐

18. Which animal has a long trunk?

a) giraffe ☐ b) camel ☐

c) elephant ☐ d) none ☐

19. Which of the following is a bird?

a) 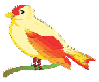 ☐ b) 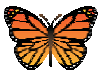 ☐ c) 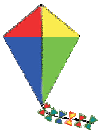 ☐ d) 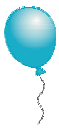 ☐

20. Where does a bird live?

a) 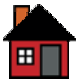 ☐ b) 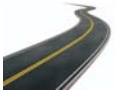 ☐ c) 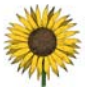 ☐ d) 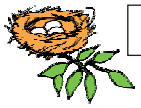 ☐

21. Which bird can see at night?

a) crow ☐ b) owl ☐

c) hen ☐ d) all can see ☐

22. What do we get from a hen?

a) 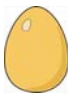 ☐ b) 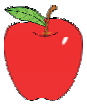 ☐ c) 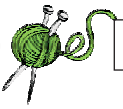 ☐ d) 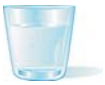 ☐

23. Which of the following cannot fly?

a) 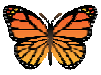 ☐ b) 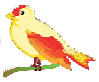 ☐ c) 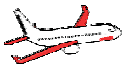 ☐ d) 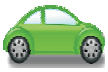 ☐

24. Where does a spider live?

a) 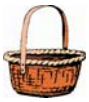 ☐ b) 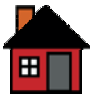 ☐ c) 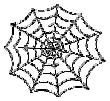 ☐ d) 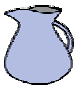 ☐

25. Which insect gives us honey?

a) ant ☐ b) bee ☐

c) mosquito ☐ d) none ☐

26. A butterfly sits on:

a) 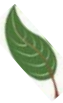 ☐ b) 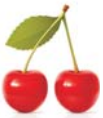 ☐ c) 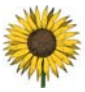 ☐ d) 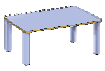 ☐

27. What do you see in a classroom?

a) 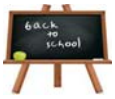 ☐ b) 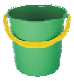 ☐ c) 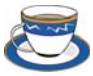 ☐ d) 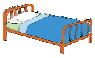 ☐

28. Which of the following is not seen in a bathroom?

a) 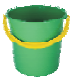 ☐ b) 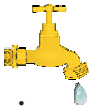 ☐ c) 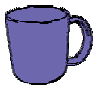 ☐ d) 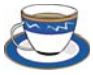 ☐

29. Which of the following is seen in the kitchen?

a) 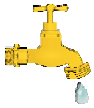 ☐ b) 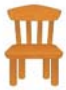 ☐ c) 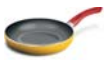 ☐ d) 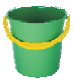 ☐

30. Where do you throw rubbish?

a) 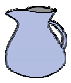 ☐ b) 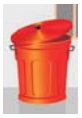 ☐ c) 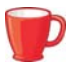 ☐ d) 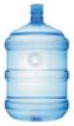 ☐

31. Which is a water transport?

a) 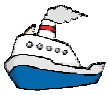 ☐ b) 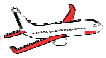 ☐ c) 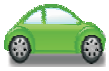 ☐ d) 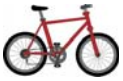 ☐

32. How many wheels are there in a car?

a) 3 ☐ b) 6 ☐

c) 2 ☐ d) 4 ☐

33. Which of the following is not a land transport?

a) ship ☐ b) jeep ☐

c) bus ☐ d) car ☐

34. Which is the fastest means of transport?

a) 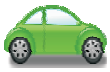 ☐ b) 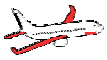 ☐ c) 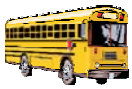 ☐ d) 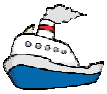 ☐

35. Which is an indoor game?

a) 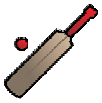 ☐ b) 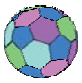 ☐ c) 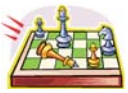 ☐ d) 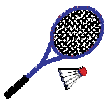 ☐

36. Which game is played with legs?

a) 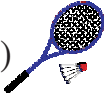 ☐ b) 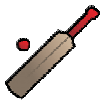 ☐ c) 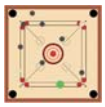 ☐ d) 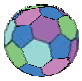 ☐

37. Which is a healthy food?

a) 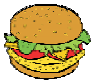 ☐ b) 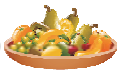 ☐ c) 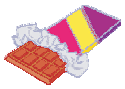 ☐ d) 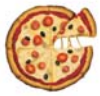 ☐

38. Which is a junk food?

a) 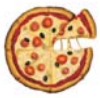 ☐ b) 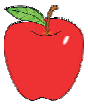 ☐ c) 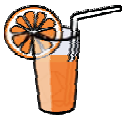 ☐ d) 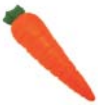 ☐

39. We use _____ on a rainy day.

a) 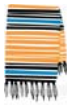 ☐ b) 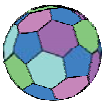 ☐ c) 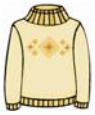 ☐ d) 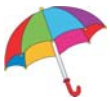 ☐

40. Which of the following cannot be eaten?

a) 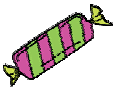 ☐ b) 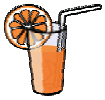 ☐ c) 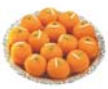 ☐ d) 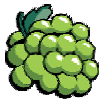 ☐

41. Which of the following shows a rainy day?

a) 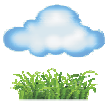 ☐ b) 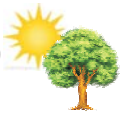 ☐ c) 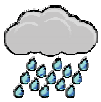 ☐ d) None ☐

42. Which of the following is related to summer season?

a) 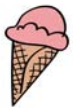 ☐ b) 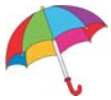 ☐ c) 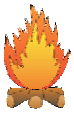 ☐ d) 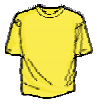 ☐

43. Which dress is for girls?

a) 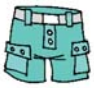 ☐ b) 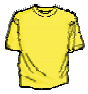 ☐ c) 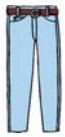 ☐ d) 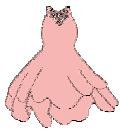 ☐

44. In which season we wear cotton clothes?

a) Rainy ☐ b) Summer ☐

c) Spring ☐ d) Winter ☐

45. How many colours are there in our National flag?

a) 5 ☐ b) 1 ☐

c) 3 ☐ d) 7 ☐

46. How many days are there in a week?

a) 3 ☐ b) 6 ☐

c) 30 ☐ d) 7 ☐

47. Where do you live?

a) 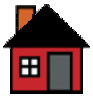 ☐ b) 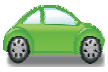 ☐ c) 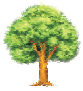 ☐ d) 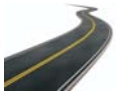 ☐

48. How many months are there in a year?

a) 7 b) 12

c) 5 d) 10

49. Which of the following is a living thing?

a) 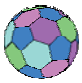 ☐ b) 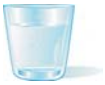 ☐ c) 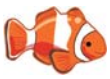 ☐ d 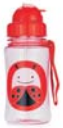 ☐

50. What is green in colour?

a) 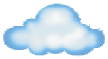 ☐ b) 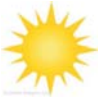 ☐ c) 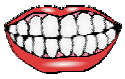 ☐ d) 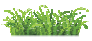 ☐

51. I am not a bird but I can fly. Who am I ?

a) 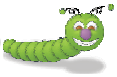 ☐ b) 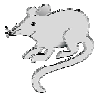 ☐ c) 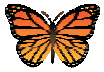 ☐ d) 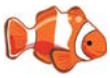 ☐

52. Which is a place of worship?

a) 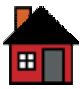 ☐ b) 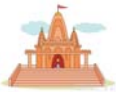 ☐ c) 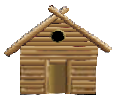 ☐ d) 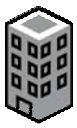 ☐

53. Which is the festival of colours?

a) Holi ☐ b) Eid ☐

c) Diwali ☐ d) Christmas ☐

54. What do we see in the sky at night?

a) 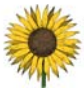 ☐ b) 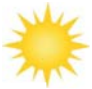 ☐ c) 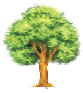 ☐ d) 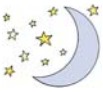 ☐

55. Which of the following shows us time?

a) 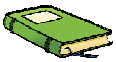 ☐ b) 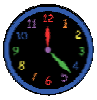 ☐ c) 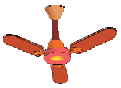 ☐ d) 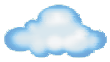 ☐

56. Which of the following is related to winter season?

a) 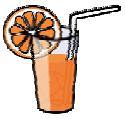 ☐ b) 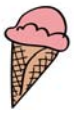 ☐ c) 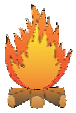 ☐ d) 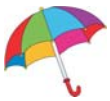 ☐

57. Which part of the body cannot be counted?

a) hair ☐ b) nose ☐

c) eyes ☐ d) fingers ☐

58. What do we generally call our father?

a) mom ☐ b) papa ☐

c) maa ☐ d) mummy ☐

59. Which of the following we cannot get from plants?

a) 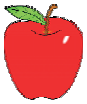 ☐ b) 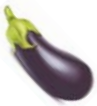 ☐ c) 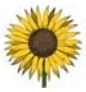 ☐ d) 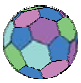 ☐

60. Which of the following is a non living thing?

a) 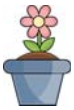 ☐ b) 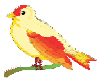 ☐ c) 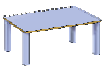 ☐ d) 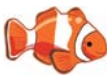 ☐

ANSWER - KEY

GENERAL KNOWLEDGE

1.	a	2.	b	3.	c	4.	d	5.	c	6.	a	7.	d
8.	c	9.	a	10.	c	11.	b	12.	d	13.	c	14.	b
15.	a	16.	d	17.	b	18.	c	19.	a	20.	d	21.	b
22.	a	23.	d	24.	c	25.	b	26.	c	27.	a	28.	d
29.	c	30.	b	31.	a	32.	d	33.	a	34.	b	35.	c
36.	d	37.	b	38.	a	39.	d	40.	b	41.	c	42.	a
43.	d	44.	b	45.	c	46.	d	47.	a	48.	b	49.	c
50.	d	51.	c	52.	b	53.	a	54.	d	55.	b	56.	c
57.	a	58.	b	59.	d	60.	c						

KNEUS SCHOLASTIC APTITUDE TEST CLASS - UKG

MODEL QUESTION PAPER

KINDLY FOLLOW THE INSTRUCTIONS

- Exam supervisor, kindly verify the roll number of the student before distributing the answer book.
- This question paper contains 40 questions and a picture to be coloured. Each question is followed by a series of choices or possible answers.
- All questions carry equal marks except the colouring which carries 10 marks.
- Try to answer every question. Your test score will be based on the number of questions you answer correctly. There is no negative marking for wrong answers.
- The students shall tick the appropriate box given near the choice of answers in the answer sheet. You may use either blue or black pen for ticking.
- Tick only one answer for each question. Double answers are scored as wrong answers.
- Keep your answer sheets on a hard surface while answering. Do not fold or crease your answer sheet.
- Do not scribble on the answer book. For rough work use the plain sheet given at the end of the book.
- When you finish your test, time permitting, you may re check your work.
- Colouring has to be done using colouring pencils alone

Q. I ..... a student.

A. ☑ am

C. ☐ is

B. ☐ are

D. ☐ can

The students shall tick ✓ on the box for their answer

HONOUR PLEDGE FOR THIS TEST:

After you have finished the exam, please read the following statement and sign your name below it.

I promise that I did not discuss any aspect of this exam with anyone other than the instructor, that I neither gave or received any unauthorized assistance on this exam, and that the work presented herein is entirely my own.

_____

(Signature)

MODEL QUESTION PAPER

Tick (✓) in the appropriate box :

1. What is the small letter of 'B'?

   a) b ☐ b) d ☐

   c) p ☐ d) q ☐

2. How many capital letters are there in the word 'UMBRELLA'?

   a) 3 ☐ b) 2 ☐

   c) 8 ☐ d) 4 ☐

3. What comes after 'Qq' ?

   a) Oo ☐ b) Pp ☐

   c) Ss ☐ d) Rr ☐

4. Find the missing letter: P , Q , R , ___ , T

   a) C ☐ b) U ☐

   c) F ☐ d) S ☐

5. Which of the following is a vowel?

   a) n ☐ b) c ☐

   c) r ☐ d) i ☐

6. Which word starts with a vowel?

   a) ant ☐ b) cup ☐

   c) box ☐ d) bin ☐

7. Find the correct vowel : m __ g

   a) a ☐ b) i ☐

   c) u ☐ d) e ☐

8. The correct spelling for 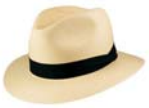 is :

   a) hat ☐ b) hit ☐

   c) hut ☐ d) none ☐

9. Which of the following is a colour?

a) rat ☐ b) red ☐

c) rib ☐ d) run ☐

10. Which set of word is rhyming?

a) ball-bus ☐ b) run-rat ☐

c) dip-dog ☐ d) pen-hen ☐

11. Which set of word is rhyming?

a) cap-nap ☐ b) log-fit ☐

c) run-bun ☐ d) pet-net ☐

12. What is the opposite of 'cold' ?

a) hot ☐ b) hard ☐

c) small ☐ b) fat ☐

13. Which word is odd?

a) ball ☐ b) cat ☐

c) doll ☐ d) hall ☐

14. Complete it: Hi! I am giraffe. I am very _____ .

a) small ☐ b) tall ☐

c) heavy ☐ d) soft ☐

15. Which is the greatest number?

a) 27 ☐ b) 79 ☐

c) 72 ☐ d) 97 ☐

16. Which number is greater than 80?

a) 89 ☐ b) 78 ☐

c) 29 ☐ d) 28 ☐

17. Find the odd one:

a) 19 ☐ b) 100 ☐

c) 17 ☐ d) 13 ☐

18.

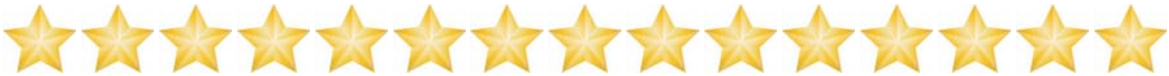

Count the stars and tell the correct number.

a) 10 ☐ b) 15 ☐

c) 12 ☐ d) 13 ☐

19. Find the biggest circle:

a) 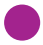 ☐ b) 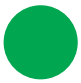 ☐ c) 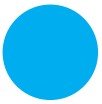 ☐ d) 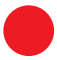 ☐

20. Which object is rectangle in shape?

a) 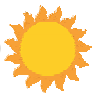 ☐ b) 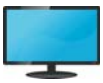 ☐ c) 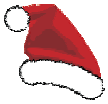 ☐ d) 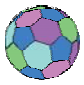 ☐

21. Add : 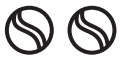 2 + 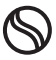 1 =

a) 2 ☐ b) 4 ☐

c) 3 ☐ d) 2 ☐

22. Complete the sequence: 10 , 20 , 30 , 40 , ____

a) 50 ☐ b) 70 ☐

c) 60 ☐ d) 80 ☐

23. Which number comes between 99 & 101?

a) 98 ☐ b) 102 ☐

c) 100 ☐ d) 90 ☐

24. Find the missing number: 58 , 57 , ____ , 55 , 54

a) 56 ☐ b) 59 ☐

c) 65 ☐ d) 95 ☐

25. Which of the following is a number name?

a) THREE ☐ b) TEA ☐

c) TREE ☐ d) NONE ☐

26. Which of the following is 5 in number?

a) 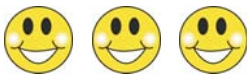 ☐

b) 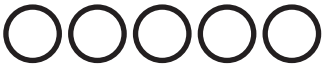 ☐

c) 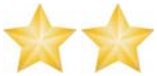 ☐

d) 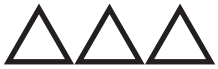 ☐

27. Which one is odd?

a) 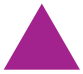 ☐

b) 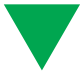 ☐

c) 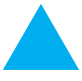 ☐

d) 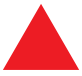 ☐

28. Which order is incorrect?

a) 10,11,12 ☐

b) 18,19,20 ☐

c) 15,20,12 ☐

d) All are correct ☐

29. Which fruit is the king of all the fruits?

a) 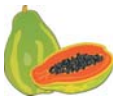 ☐

b) 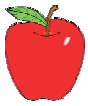 ☐

c) 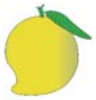 ☐

d) 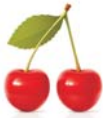 ☐

30. Which body part helps us to see?

a) 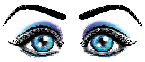 ☐

b) 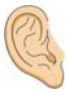 ☐

c) 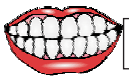 ☐

d) 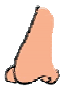 ☐

31. Which flower is yellow in colour?

a) 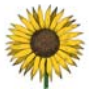 ☐

b) 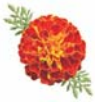 ☐

c) 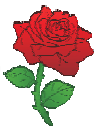 ☐

d 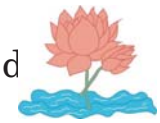 ☐

32. What do we get from cow?

a) 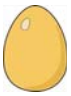 ☐

b) 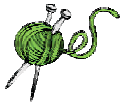 ☐

c) 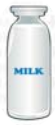

☐

d) 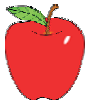 ☐

33. Which of the following is a bird?

a) 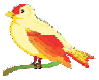 ☐

b) 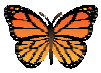 ☐

c) 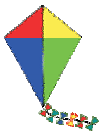 ☐

d) 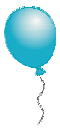 ☐

34. What do you see in a classroom?

a) 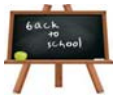

☐

b) 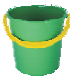 ☐

c) 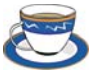 ☐

d) 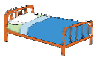 ☐

35. Which of the following is not a land transport?

a) ship ☐

b) jeep ☐

c) bus ☐

d) car ☐

36. Which of the following is related to summer season?

a) 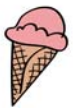 ☐ b) 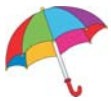 ☐ c) 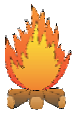 ☐ d) 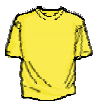 ☐

37. How many colours are there in our National flag?

a) 5 ☐ b) 1 ☐

c) 3 ☐ d) 7 ☐

38. Which is the festival of colours?

a) Holi ☐ b) Eid ☐

c) Diwali ☐ d) Christmas ☐

39. Which part of the body cannot be counted?

a) hair ☐ b) nose ☐

c) eyes ☐ d) fingers ☐

40. Which of the following is a non living thing?

a) 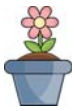 ☐ b) 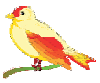 ☐ c) 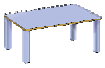 ☐ d) 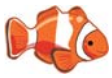 ☐

Colour the given picture.

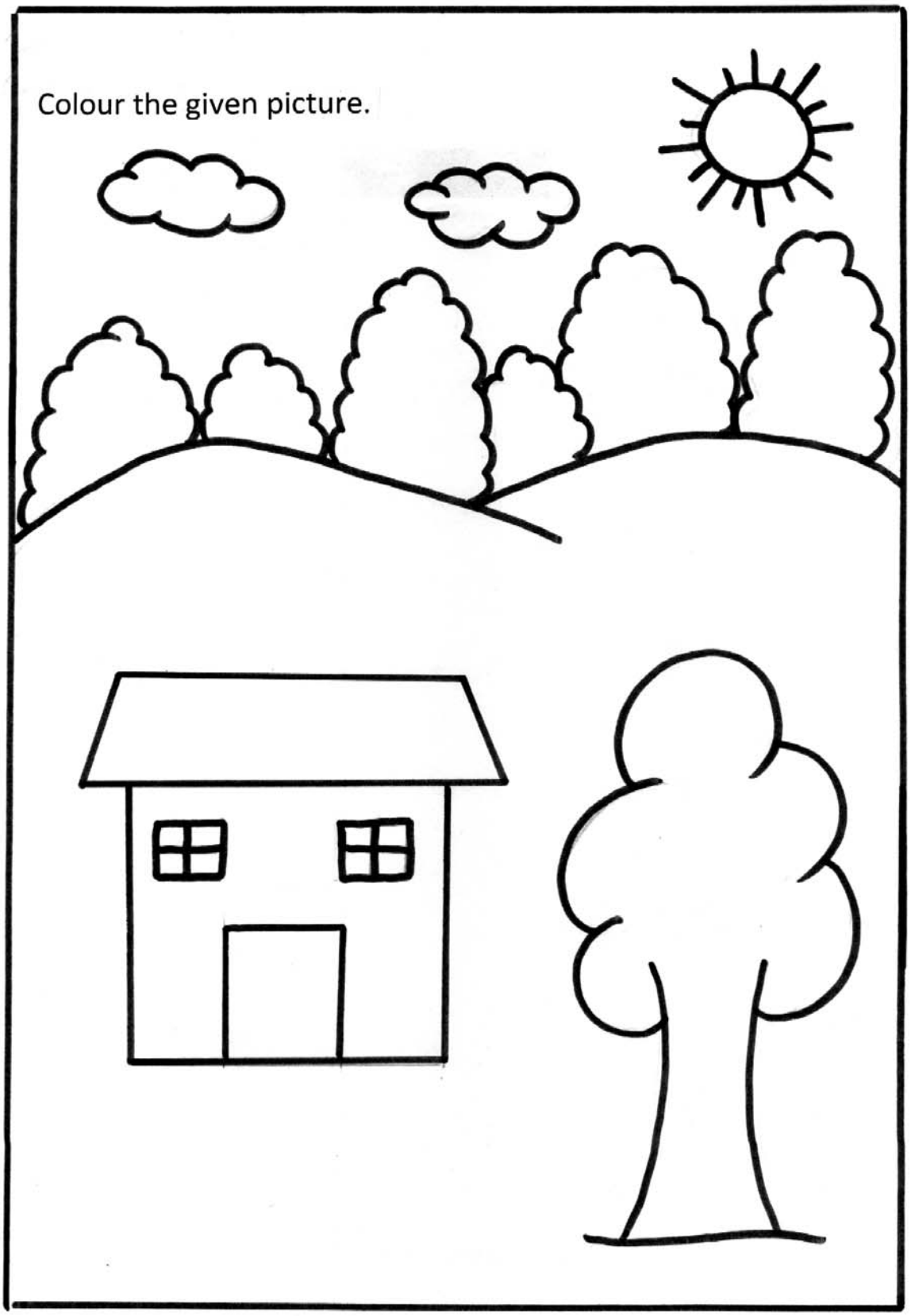

Colour the given picture.

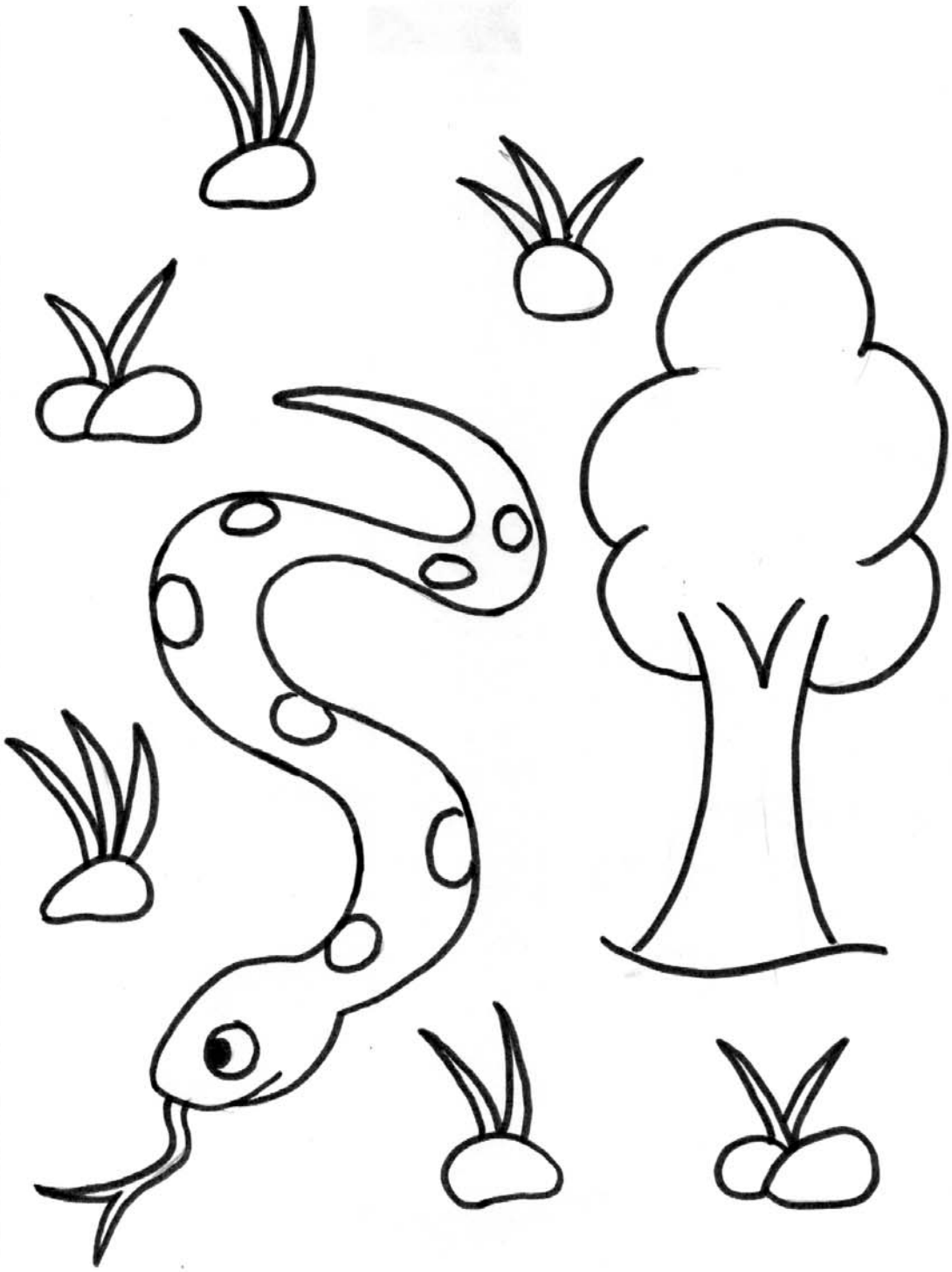

Colour the given picture.

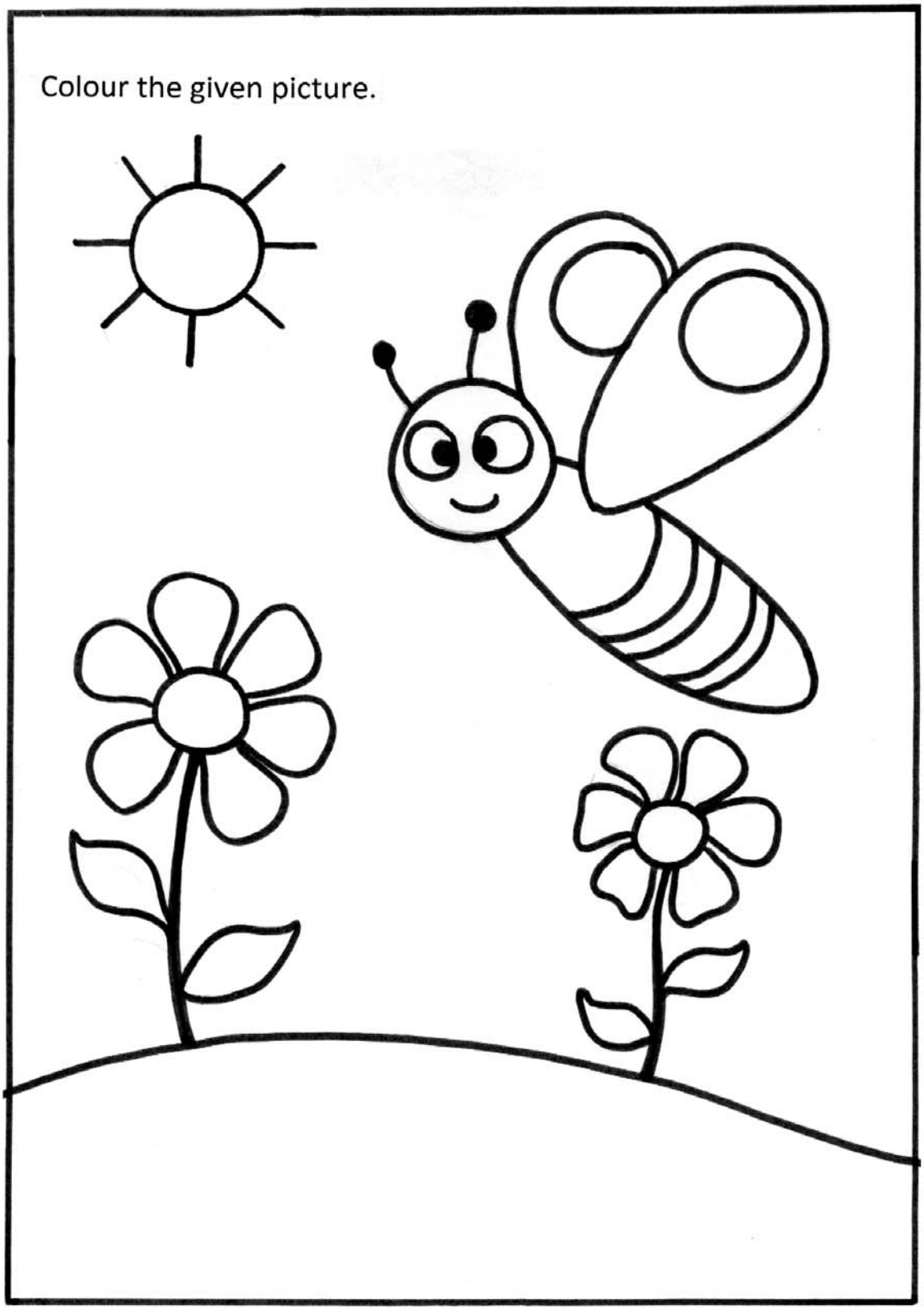

Colour the given picture.

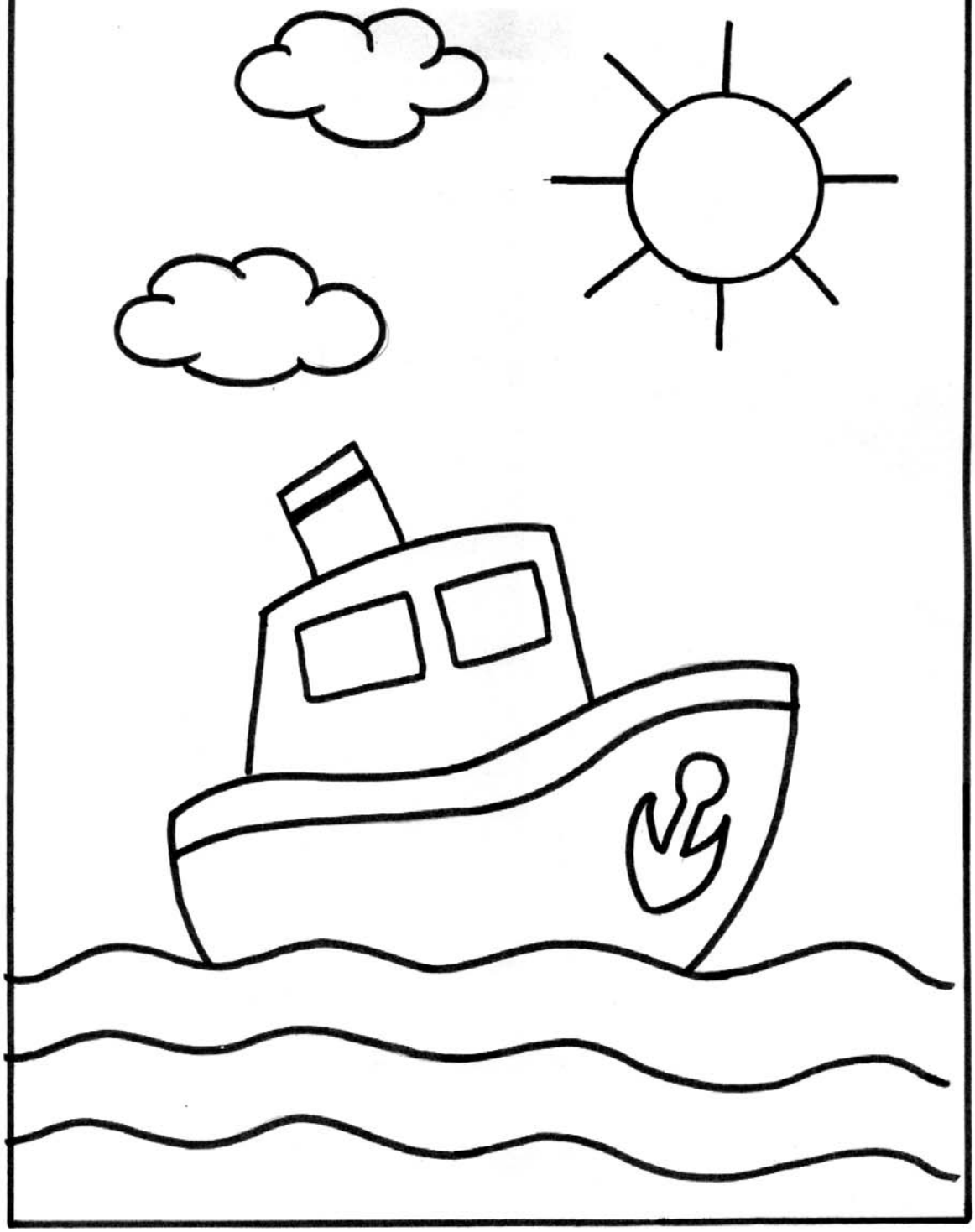

Our Organization

KUSHT NIYANTRAN EVUM UNMOOLAN SAMITI (KNEUS) is a registered voluntary organization working to help people suffering from leprosy, HIV/AIDS, TB, and other communicable diseases in the states of U.P., Uttarakhand and Delhi for more than two decades. In the year 1987 KNEUS started working in 57 leprosy colonies in the western U.P. and treated over 5000 leprosy patients. In 1992 this work was extended to villages and cities, where through house to house surveys and health education programmes patients were detected and treated. The leprosy focussed services carried out by the organization have been extended to TB after integration of leprosy treatment into general health in 2003. The systematic and scientific approach planned and implemented by KNEUS has yielded desired results over the years.

Objective

To collaborate and work towards the achievement of the national aim of controlling and eliminating leprosy, Tuberculosis and other communicable diseases.

Our Activities

1. LEPROSY

SET Project under NLEP

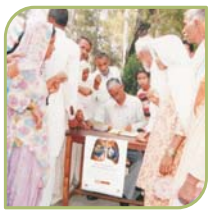

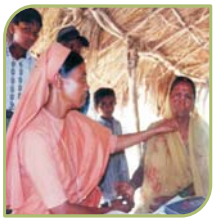

KNEUS takes pride in saying that its committed workers till now have detected 42054 leprosy patients of whom 37403 have completed treatment and are cured till March 2014. Our interventions have helped them to lead a life of dignity and self respect. Our leprosy mission will continue until such time that the once dreaded disease is totally eradicated and the handicaps due to leprosy are totally taken care of.

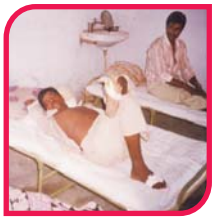

Our present activity include doing IEC (Information, Education and Communication) in tune with the government guidelines of SET (Survey Education and treatment) modified (2004) and DPMR (Disability Prevention and Medical Rehabilitation) activities as per government guidelines.

2. TUBERCULOSIS

Designated Microscopy cum Treatment Centre Under RNTP

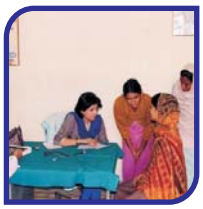

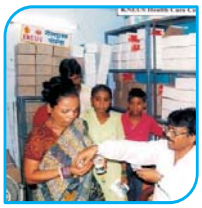

Tuberculosis (TB) is a major public health problem in India. India accounts for one-fifth of the global TB incident cases. Each year nearly two million people in India contract Tb of which around 0.87 million are infectious cases. It is estimated that around 3,30,000 Indians die due to TB.

Since 1993, the government of India has been implementing the WHO-recommended DOTS strategy via the Revised National Tuberculosis Control programme (RNTCP). We have partnered with RNTCP for implementing DOTS at district & state levels.

Our approach focuses on the diagnosis, registration of the patient and medical supply (DOTS) in the poorest and most remote areas of U.P. and Uttarakhand.

3. HIV / AIDS AWARENESS PROGRAM

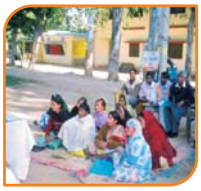

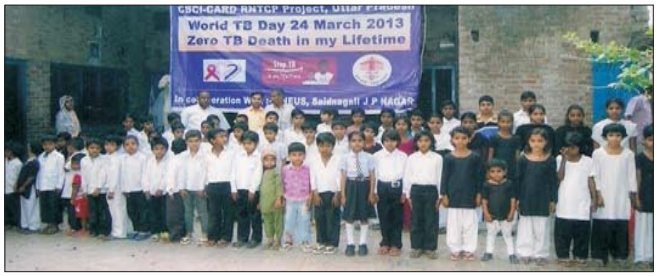

TB and HIV are heavily intertwined, each increasing the morbidity of the other. In India there are over five million HIV positive individuals. KNEUS have three DMC s in the NCR (Bhangel, Noida Sector 10 and Khora village of Ghaziabad district). All the patients coming to the DMC s undergo ICTC test and positive cases are cared by being put into medication free of cost.

4. REHABILITATION PROGRAM

SAANJH NIVAS

Saanjh Nivas is a place to help the old and destitute. This is a project under construction. The aim of this programme is to provide shelter and medical aid to those deserted by their own kith and kin with love and respect. Under this programme the old and destitute will be looked after free of cost at Saanjh Nivas.

Kusht Niyantran Evum Unmoolan Samiti (KNEUS)
11, Knowledge Park-1, Greater Noida, Uttar Pradesh, India
Contact No. : 09717380629
E-mail : kneusgnoida@gmail.com, contact@kneus.org
Visit us : www.kneus.in